Math Virtual Learning

2nd Grade Telling Time to the Nearest 5 Minutes

April 14, 2020

2nd Grade Math
Lesson: April 14, 2020

Learning Target:
Students will tell time to the nearest 5 minutes using a.m. and p.m.

Background: This is a review lesson from 2nd Grade

- Students learn to tell time by the hour and ½ hour in 1st grade
- Students learn to tell time to the nearest 5 minutes in 2nd grade

Let's Get Started:

Watch Video:

1. Anchor Lesson
2. Difference between A.M. and P.M.

HINT:

A.M. starts at 12:00 (midnight)

P.M. starts at 12:00 (noon)

Practice #1a:

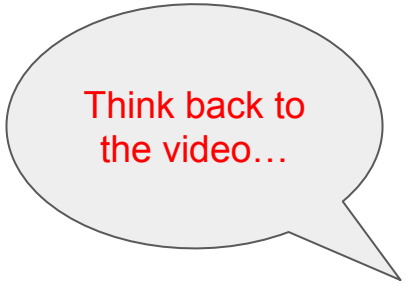

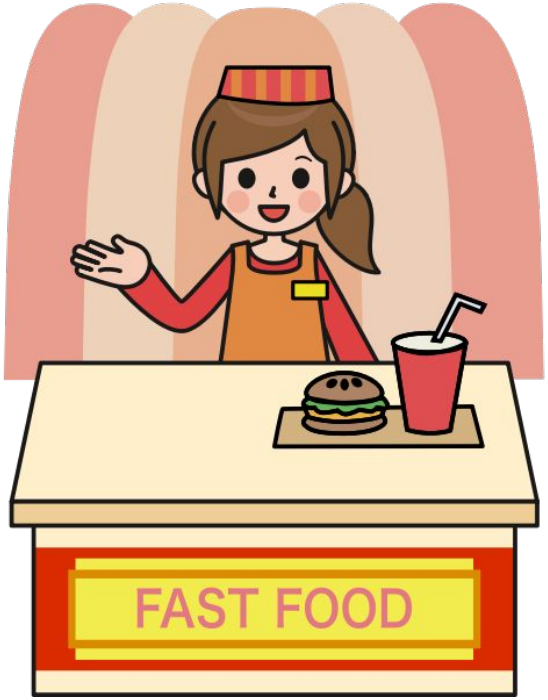

Hannah has to work at noon, in the middle of the day. What time does Hannah have to work?

12:00 a.m.

12:00 p.m.

Practice #1b:

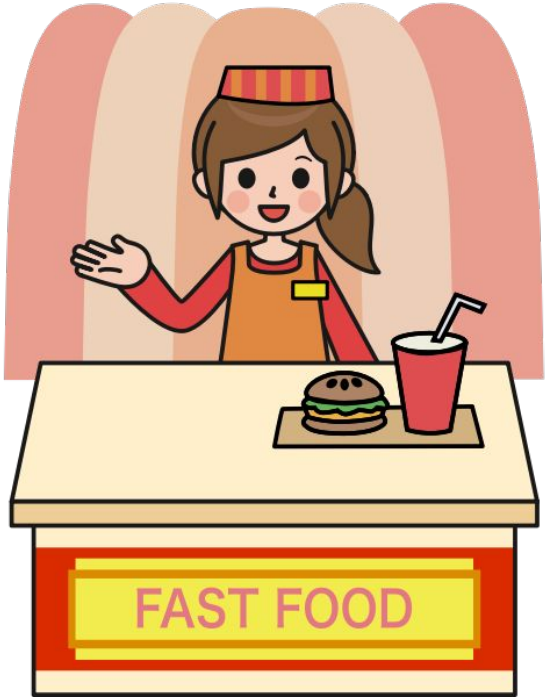

Hannah has to work at noon, in the middle of the day. What time does Hannah have to work?

Think back to the video…

12:00 a.m.

12:00 p.m.

Practice #2a:

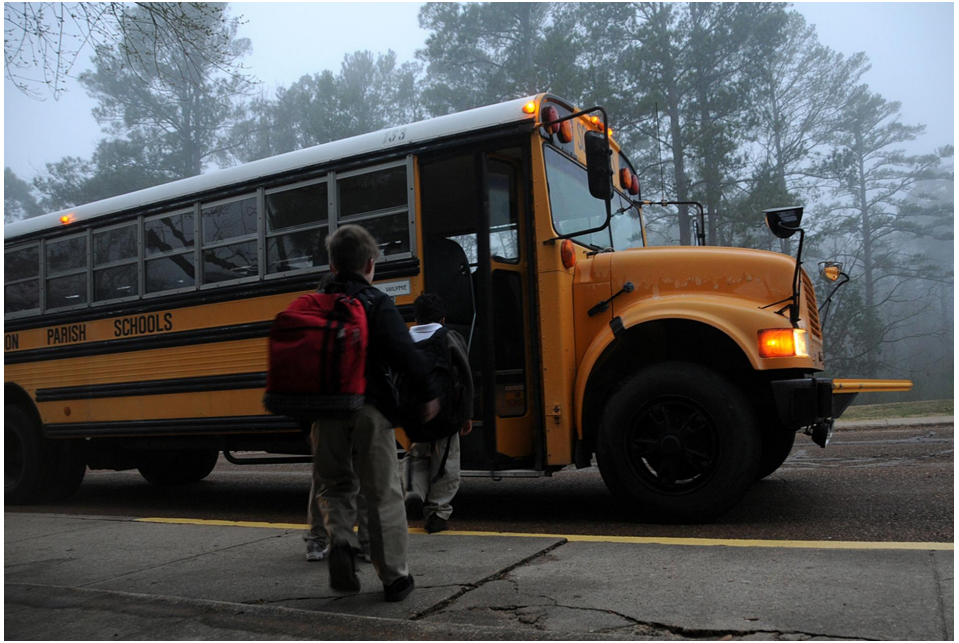

What time of day would they be getting on the bus for school?
Go to the next slide to find the answer.

Think back to the video…

8:00 a.m.

8:00 p.m.

Practice #2b:

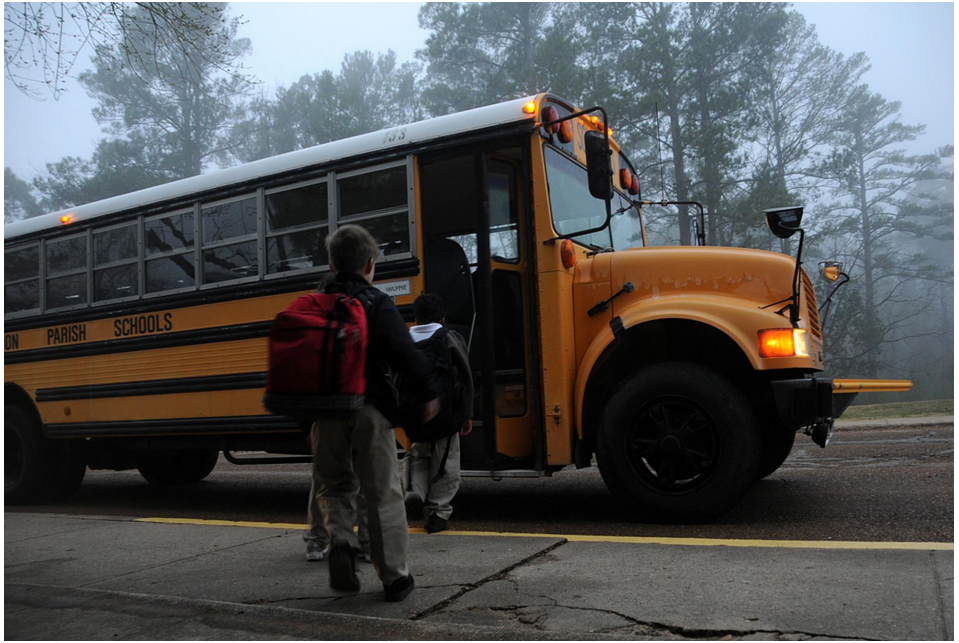

What time of day would they be getting on the bus for school?

Think back to the video…

8:00 a.m.

8:00 p.m.

Practice #3a:

Angie and Sammy have reading time at 10:30 every morning at school. Who has the correct answer? How do you know?

Go to the next slide for the answer.

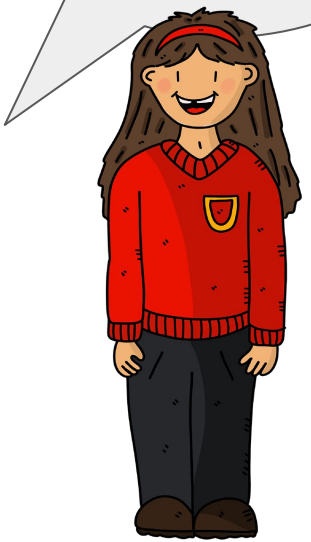

Angie
I think reading time is at 10:30 am because am is at the beginning of each day. If it were 10:30 pm that would be past my bedtime.

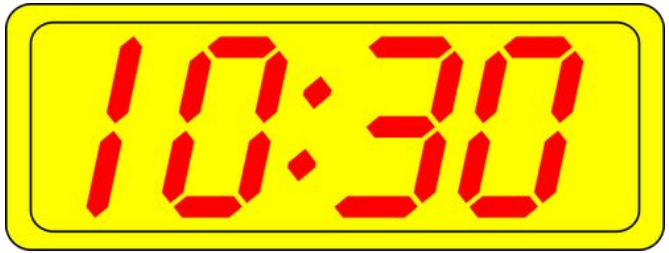

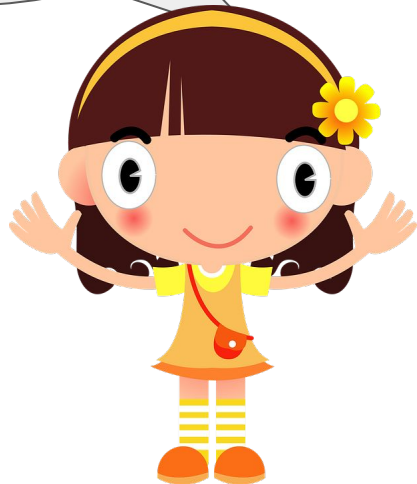

Sammy
I think our reading time is at 10:30 pm because pm is later in the day after we start school.

Practice #3b:

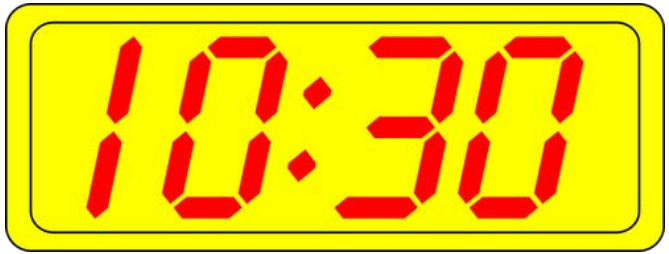

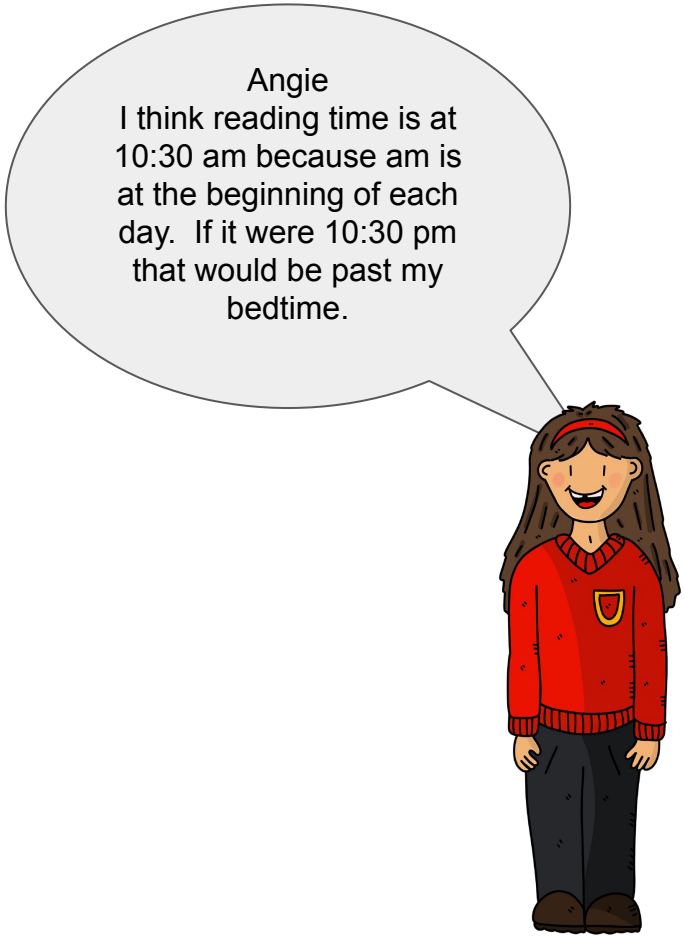

Angie is correct!

Practice #4a:

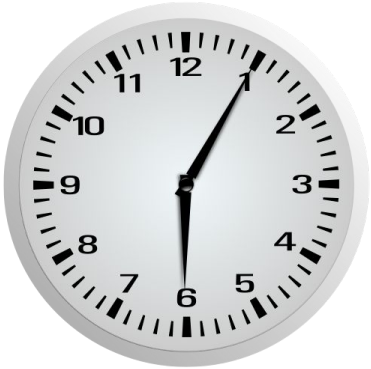

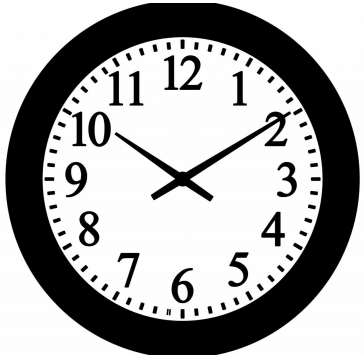

Math the analog clock to the time.
Look on the next slide for the answers.

8:45

3:00

6:05

10:10

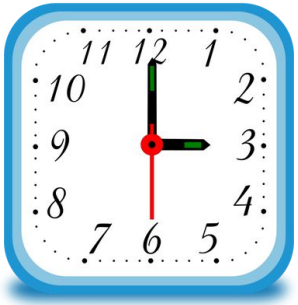

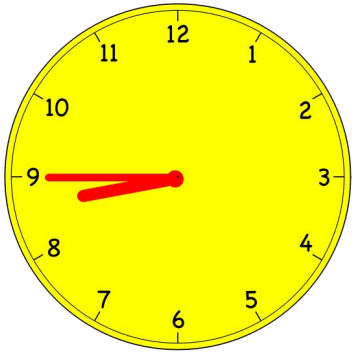

Practice #4b:

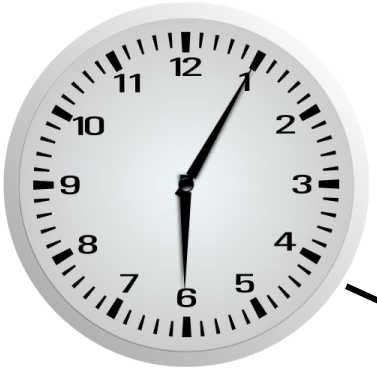

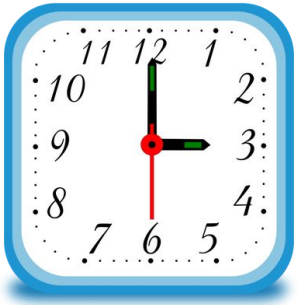

8:45

3:00

6:05

10:10

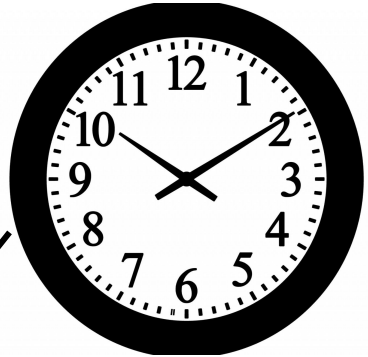

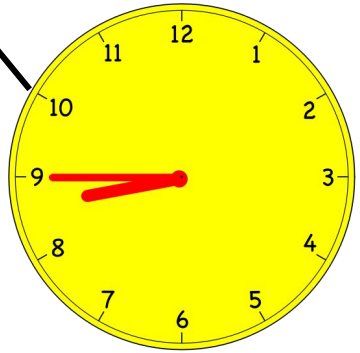

Choice Board: Here are more ways to practice telling time.

SplashLearn 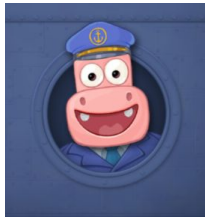	Time Teller 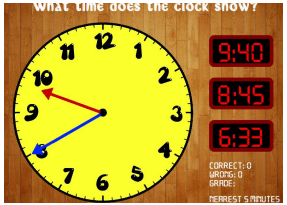	Time Hunter 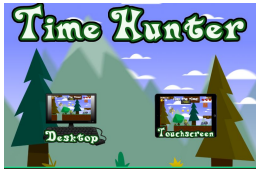
Giraffe Pull Time 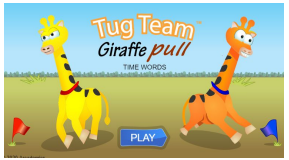	Giraffe Dash Time 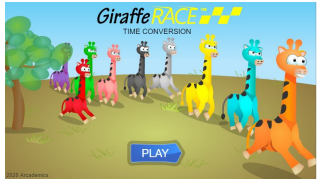	Puzzle Pic Time 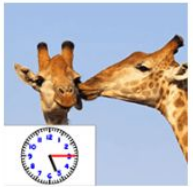
Time Travel 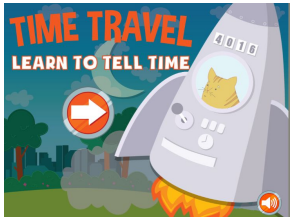	Time Punch 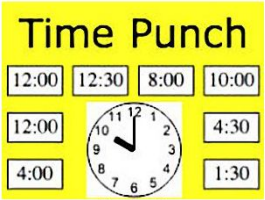	Telling Time Video 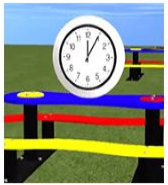

Example of a game from the Choice Board

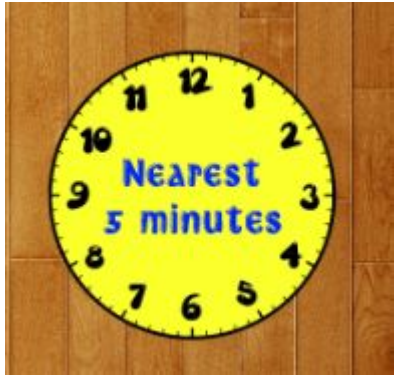

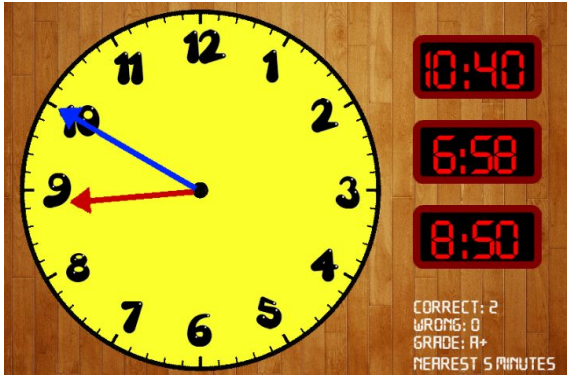

Go to this website:

Time Teller

1. Select either computer or tablet.
2. Then choose NEAREST 5 MINUTES.
3. Wait for the hands to stop moving. Then select the time.
4. Look in the bottom right corner to see how you are doing.

Self Check:

Go tell someone in your home your answers.

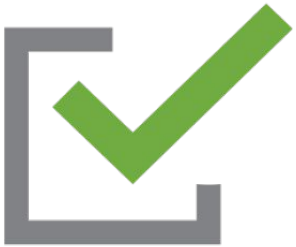

1. Was this lesson?
   - ❑ easy,
   - ❑ just right
   - ❑ hard

2. Find a clock or watch in your house and tell someone what time it is.

   -Challenge: What time will it be in 3 hours and 30 minutes?