Inspiring Greatness

INDEPENDENCE SCHOOL DISTRICT

Social Studies Virtual Learning

4th Grade U.S. Regions

April 7th, 2020

4th Grade Social Studies
Lesson: April 7th, 2020

Learning Target:

Students will locate and describe the West and Southwest regions of the United States.

Background:

This is a review lesson from Quarter 1 of Fourth Grade.

- In 2nd grade, students learn to **read and construct maps.**
- In 3rd grade, students learn to **identify major cities, rivers, and regions of Missouri**.
- In 4th grade, students learn to **name and locate specific regions, states, capitals, river systems, and mountain ranges in the U.S.**

Let's get started!

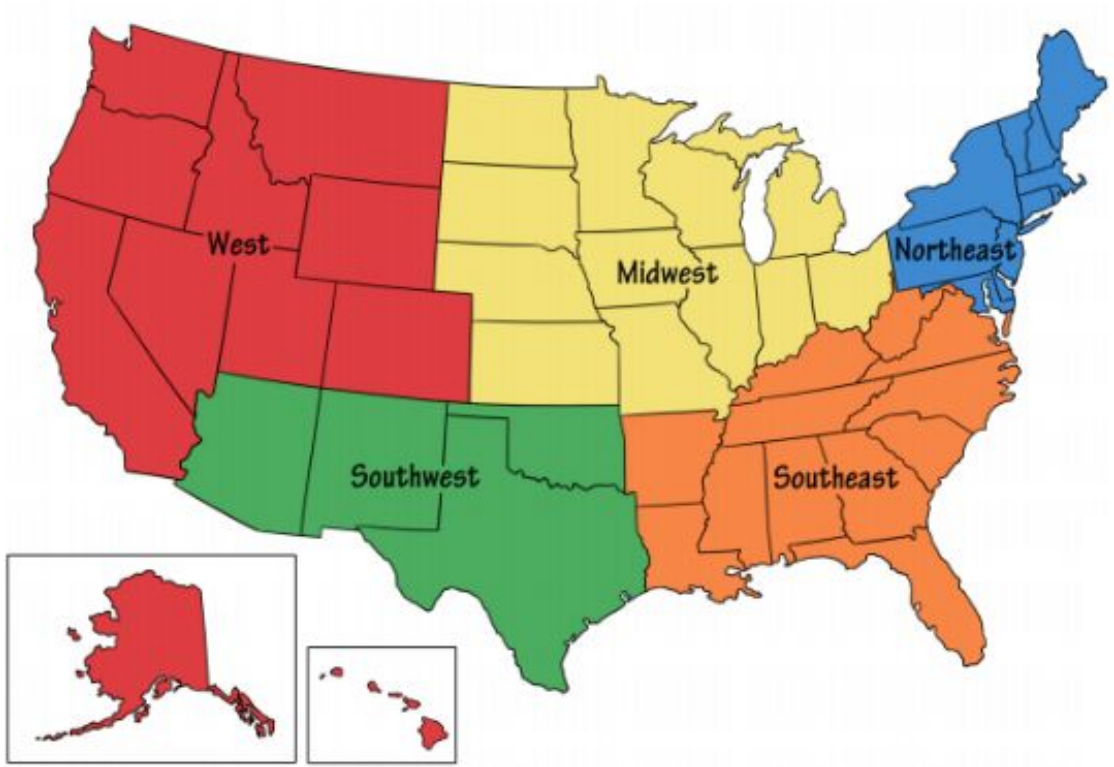

Recall from yesterday that there are 5 regions in the United States. Review them here.

Today, you will learn about 2 regions: West and Southwest.

First, watch The West Video.

Then, watch The Southwest Video.

Guided Practice:

1.

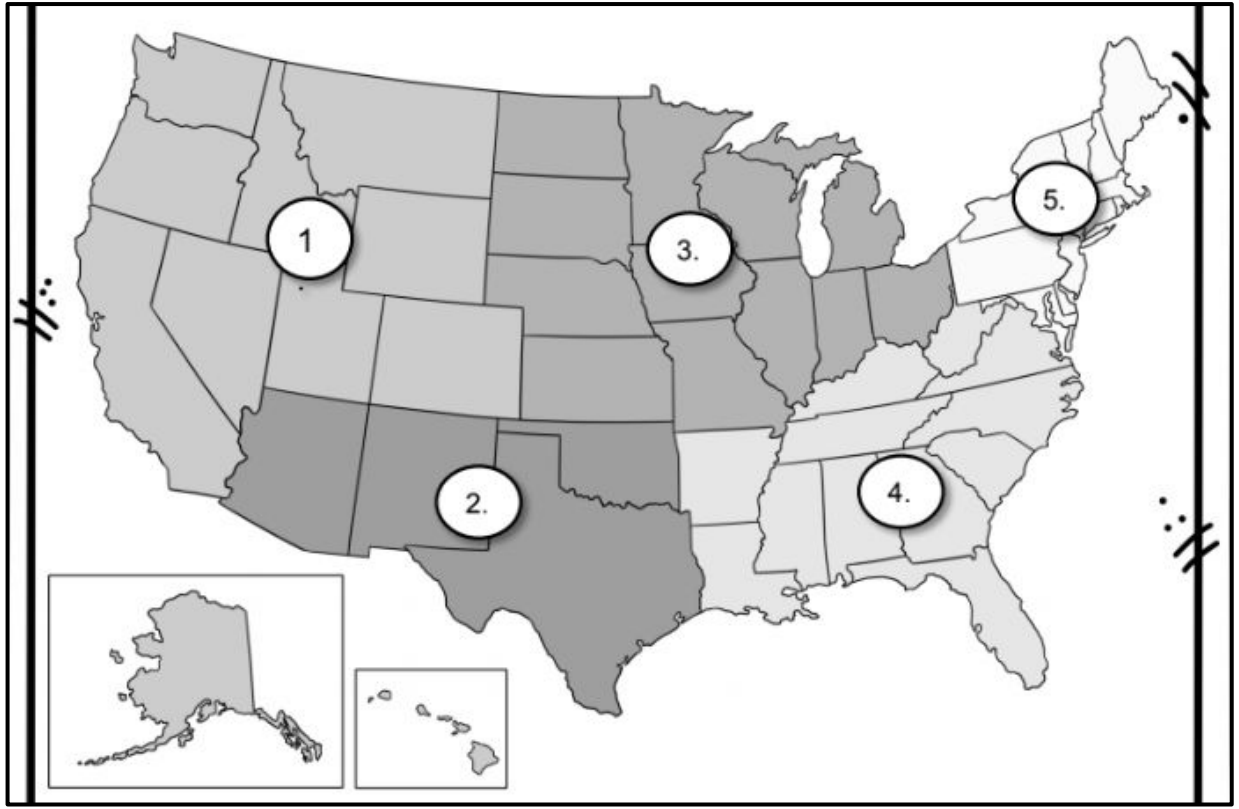

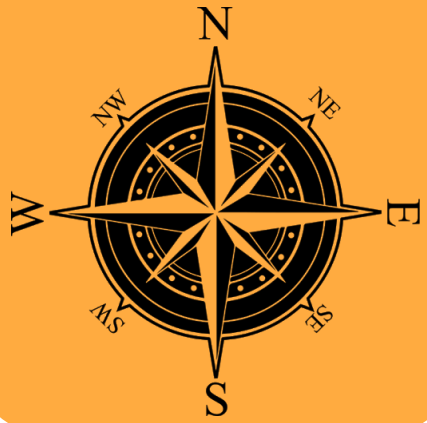

Which number marks the **West** region of the U.S. on the map?

HINT:

Use the directions on the compass rose to point you in the right direction.

Guided Practice:

1.

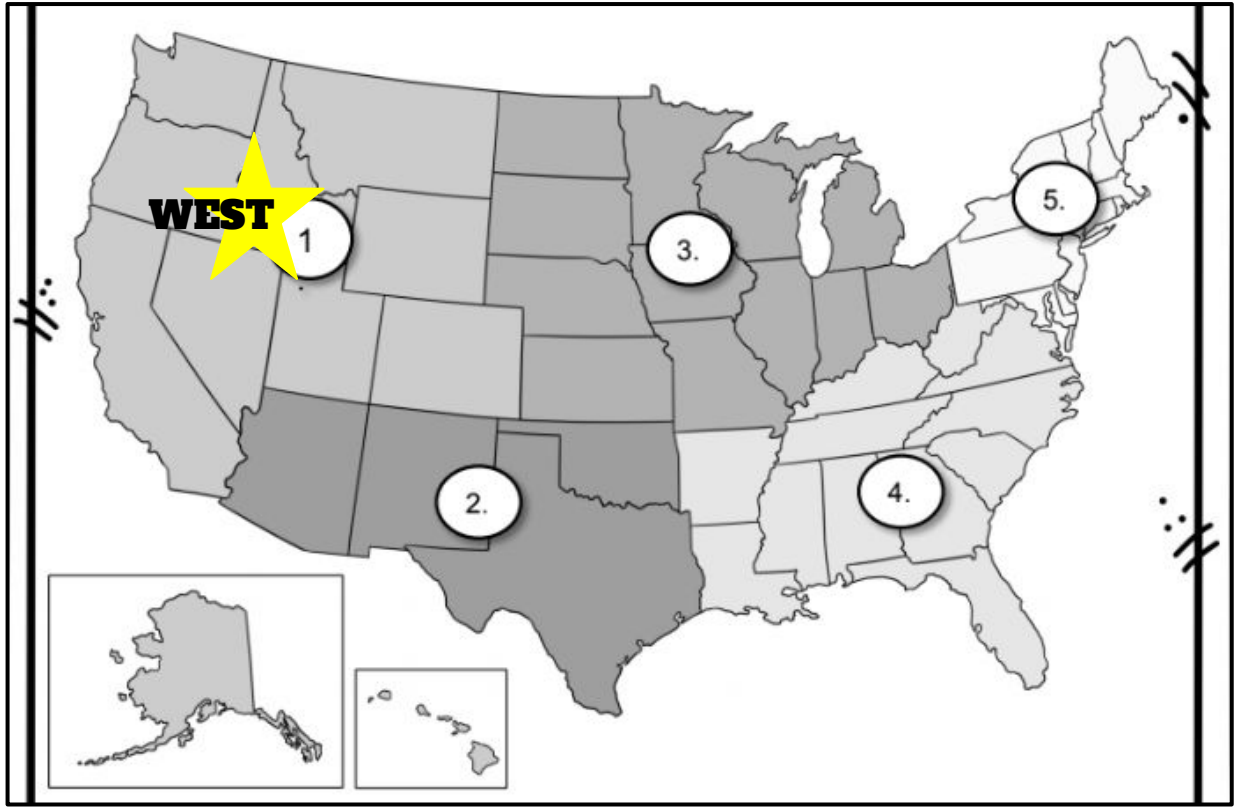

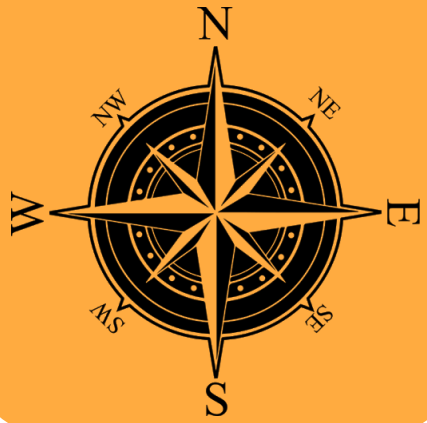

Which number marks the **West** region of the U.S. on the map?

HINT:

Use the directions on the compass rose to point you in the right direction.

Guided Practice:

2.

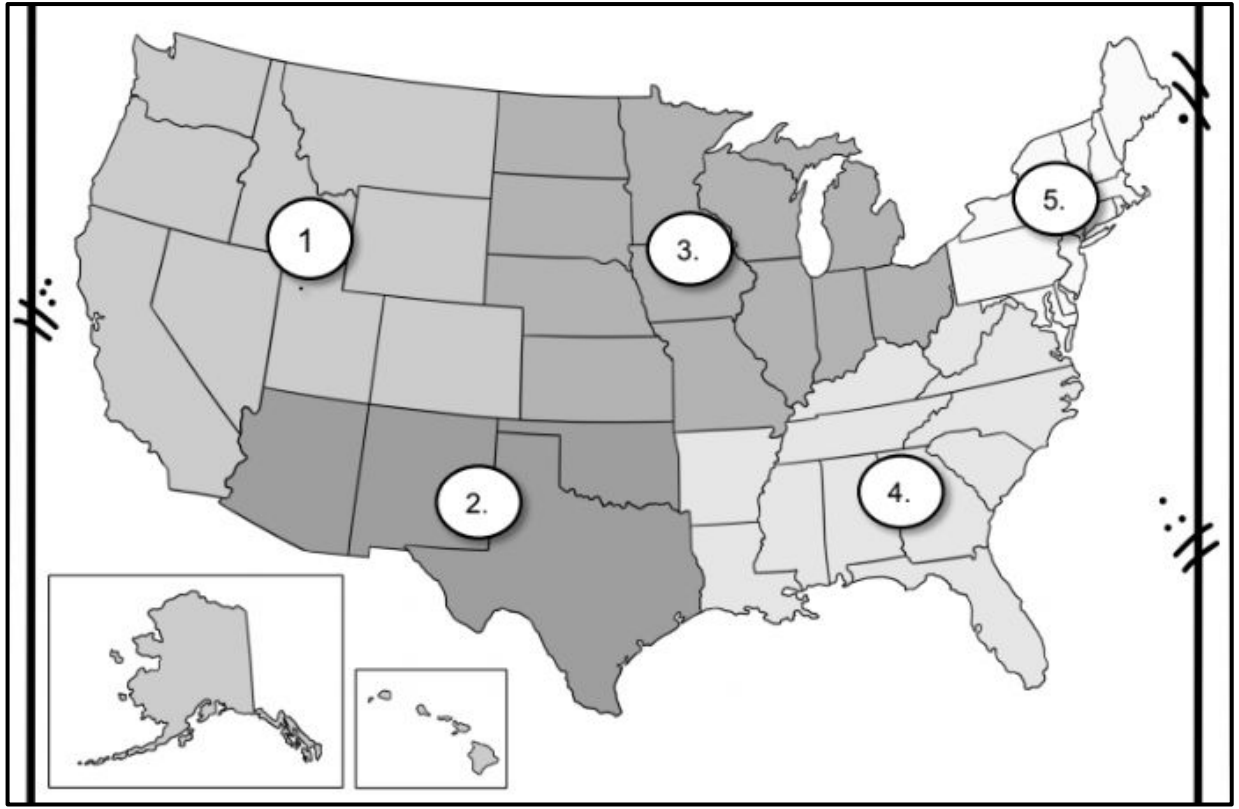

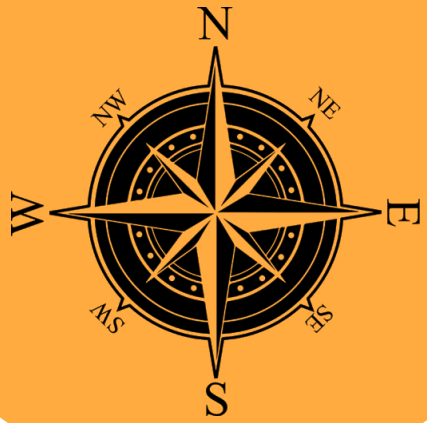

Which number marks the **Southwest** region of the U.S. on the map?

HINT:

Use the directions on the compass rose to point you in the right direction.

Guided Practice:

2.

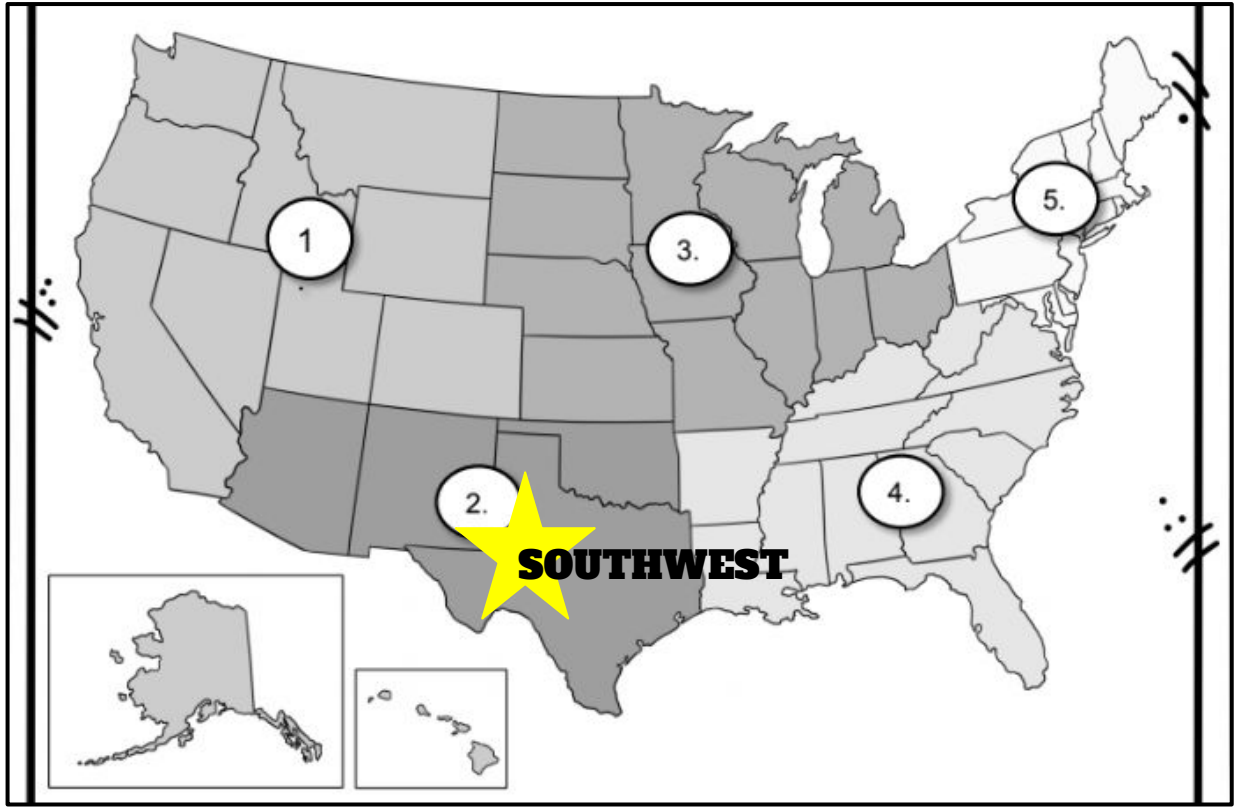

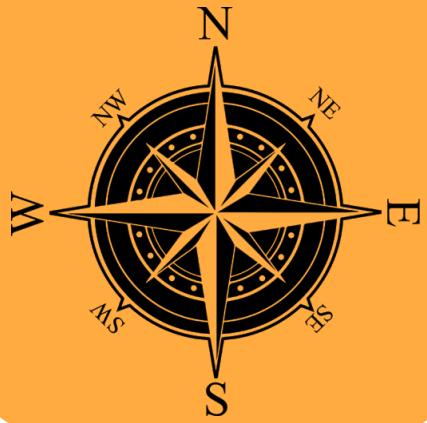

Which number marks the **Southwest** region of the U.S. on the map?

HINT:

Use the directions on the compass rose to point you in the right direction.

Guided Practice:

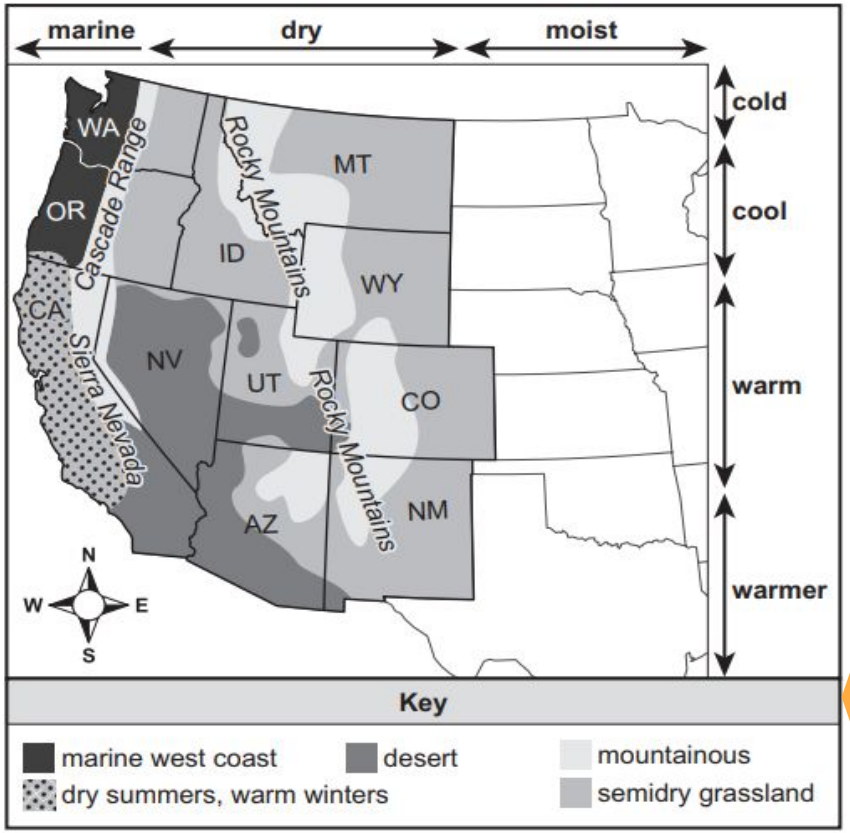

HINT: Use the key and labels to help you!

**This map includes states in the West region and two states in the Southwest region.*

Use the map to answer the following:

3. Which state has the largest amount of desert?

_____

4. Which is the largest mountain range in the area shown?

a. Cascade Range
b. Sierra Nevada
c. Rocky Mountains

Guided Practice:

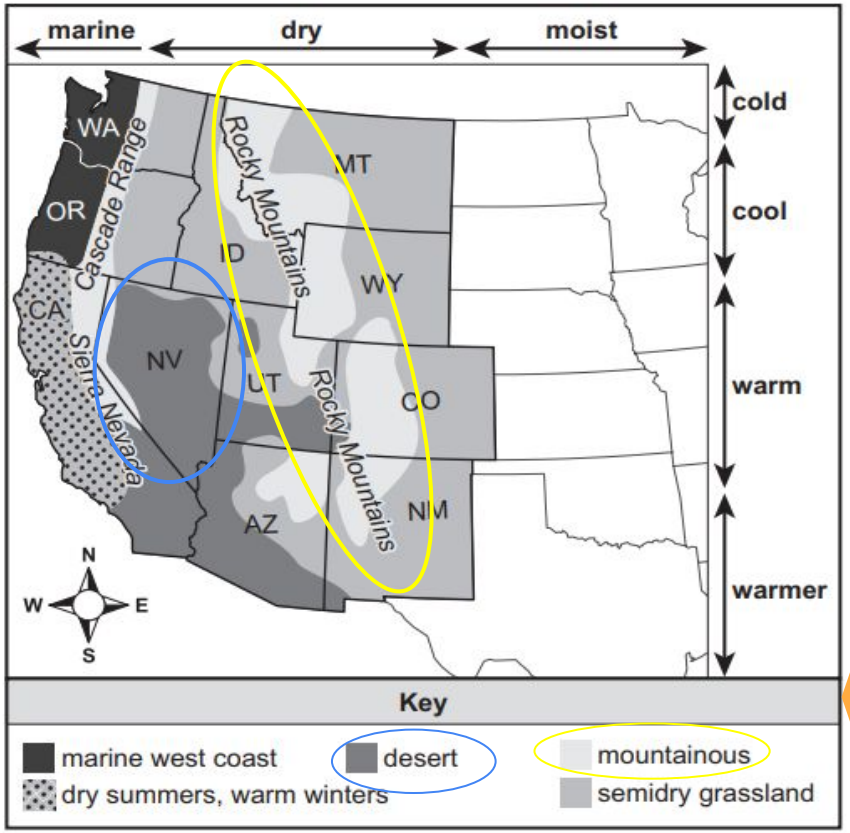

HINT: Use the key and labels to help you!

**This map includes states in the West region and two states in the Southwest region.*

Use the map to answer the following:

3. Which state has the largest amount of desert?

Nevada

4. Which is the largest mountain range in the area shown?

a. Cascade Range
b. Sierra Nevada
★ Rocky Mountains

Practice on your own!

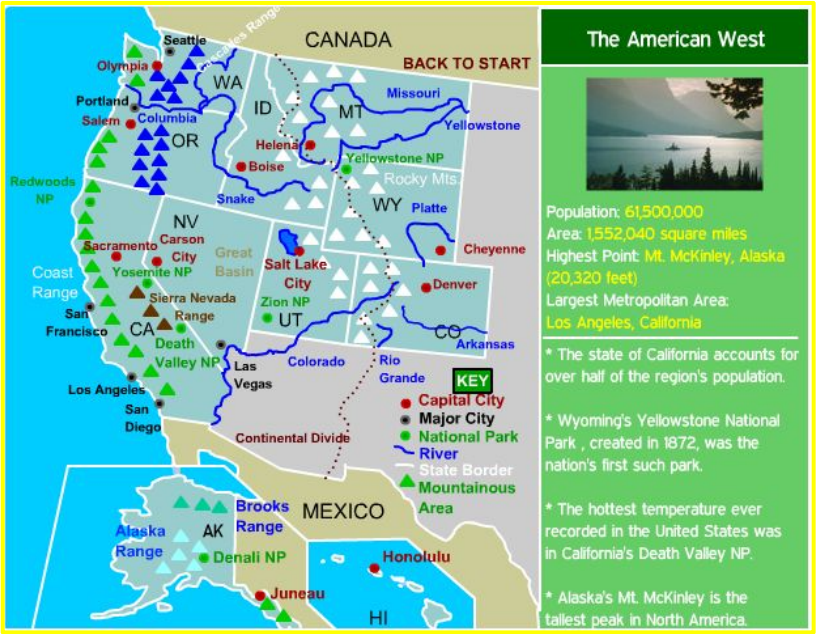

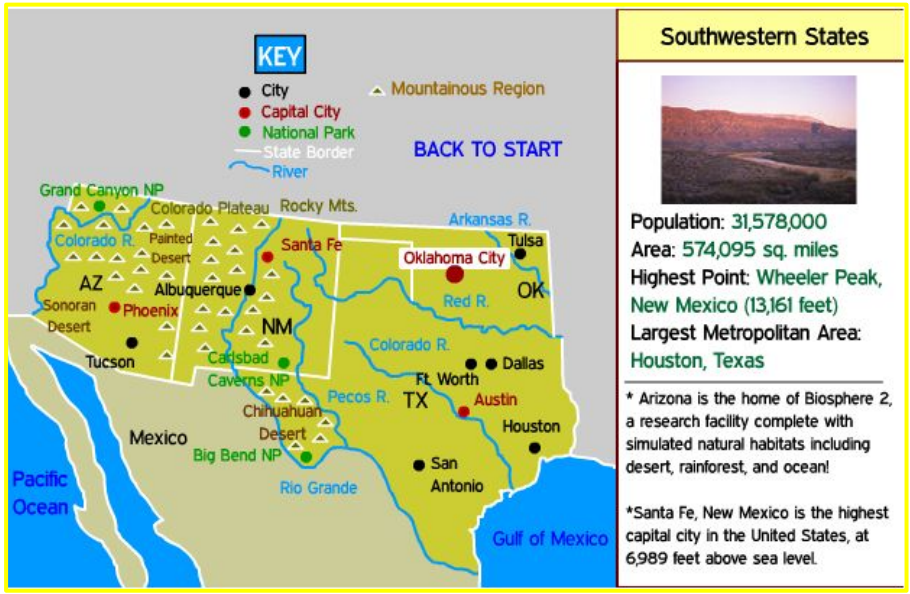

Click each image to explore landmarks, parks, cities, and other awesome features of each region you learned about today! Choose at least 5 from each to click and read.

More practice on your own...

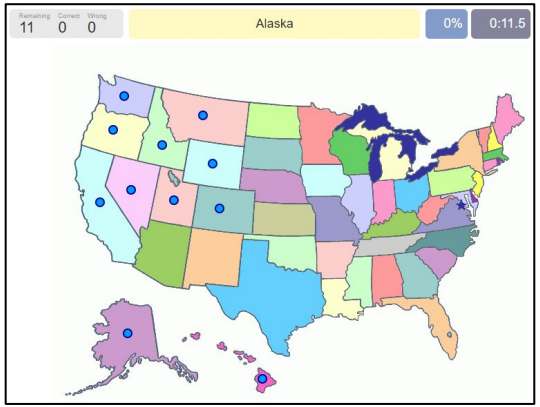

For further practice, try identifying which states are in the West and Southwest!

Directions:

- ➔ Click [West Region Quiz]() or [Southwest Region Quiz]().
- ➔ The name of a state in that region will be shown at the top of the game screen.
- ➔ Click the blue dot on the given state.
- ➔ When you're finished, check your score! If it's below 100%, you can try again!

Self Check

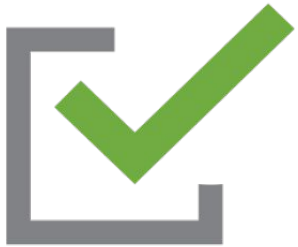

1. Was this lesson...
   - ❑ too easy?
   - ❑ just right?
   - ❑ too difficult?
2. Ask someone in your home if they have ever been to the West or Southwest. If so, what was it like?
3. THINK: Would you ever want to go on a vacation in one of those regions? Why or why not?