Inspiring Greatness

ISD

INDEPENDENCE SCHOOL DISTRICT

Social Studies Virtual Learning

4th Grade U.S. Regions

April 9th, 2020

4th Grade Social Studies
Lesson: April 9th, 2020

Learning Target:

Students will locate and describe the <u>Southeast</u> region of the United States.

Background:

This is a review lesson from Quarter 1 of Fourth Grade.

- In 2nd grade, students learn to **read and construct maps.**
- In 3rd grade, students learn to **identify major cities, rivers, and regions of Missouri**.
- In 4th grade, students learn to **name and locate specific regions, states, capitals, river systems, and mountain ranges in the U.S.**

Let's get started!

Don't forget that there are 5 regions in the United States! Review them here.

Today, you will learn about one of these regions: The Southeast.

First, go on a Virtual Trip to the South East!

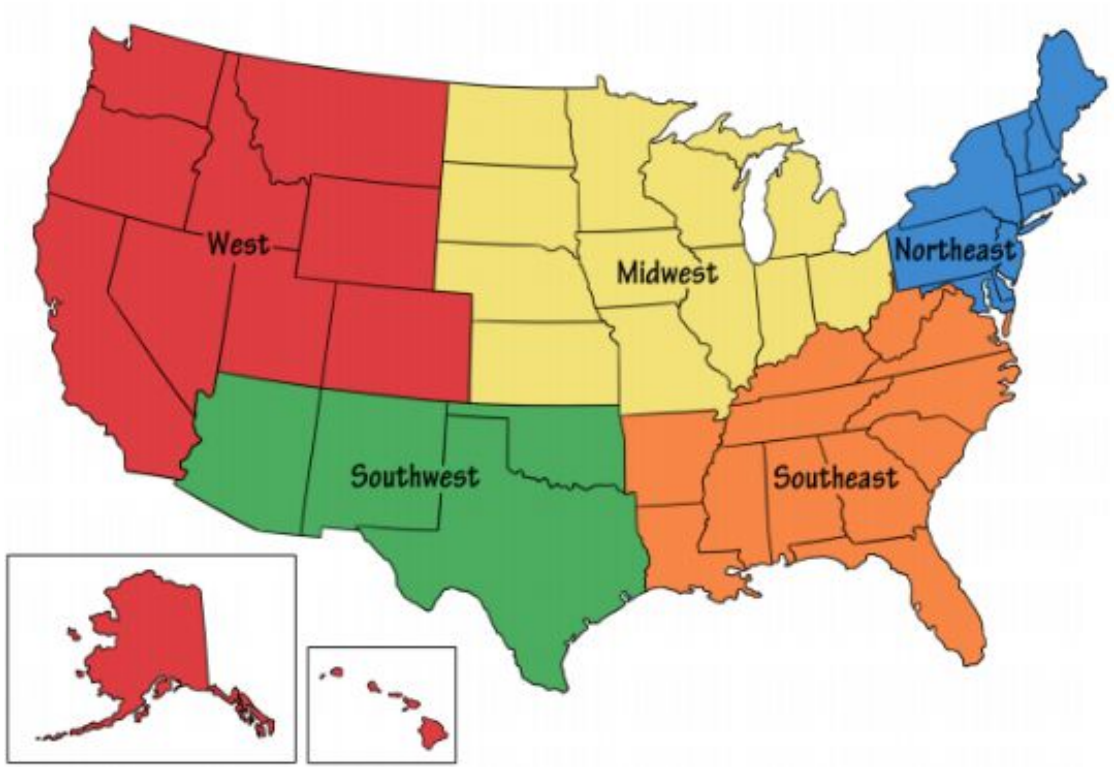

Next, watch the Southeast Video.

Guided Practice:

1.

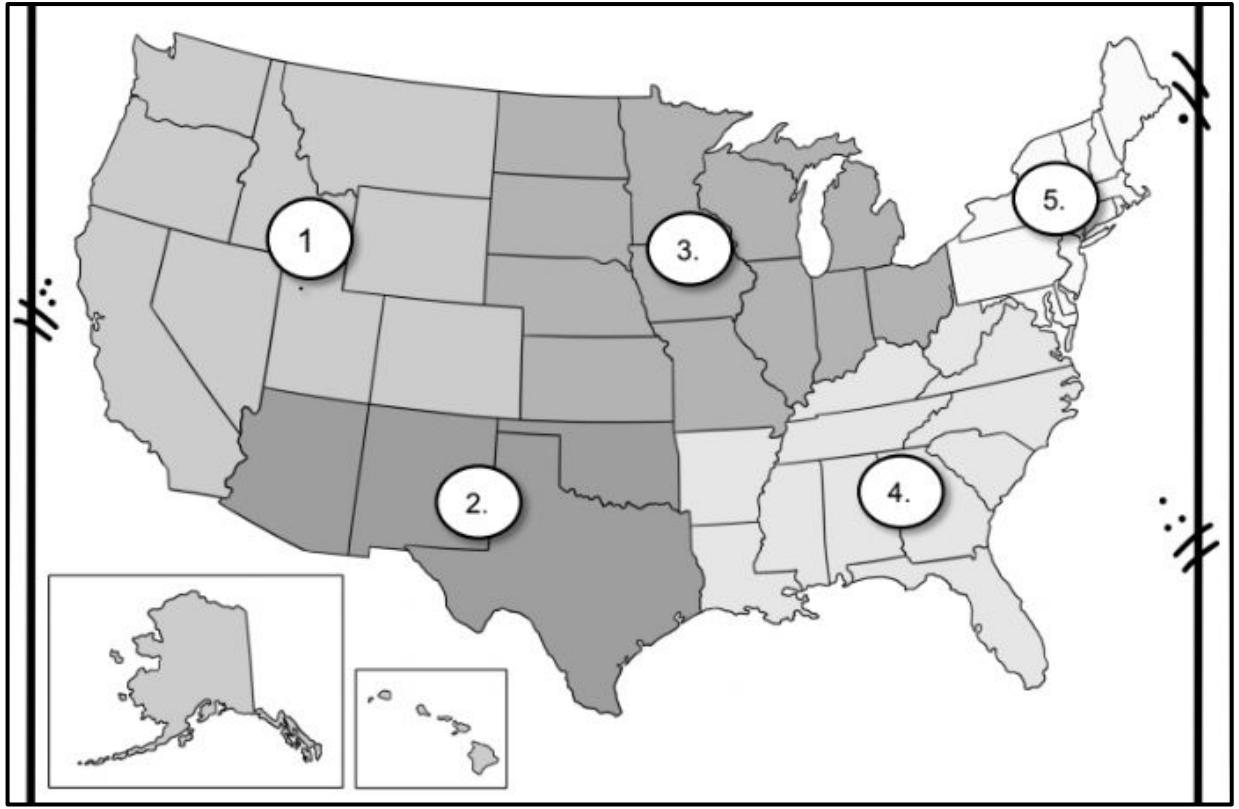

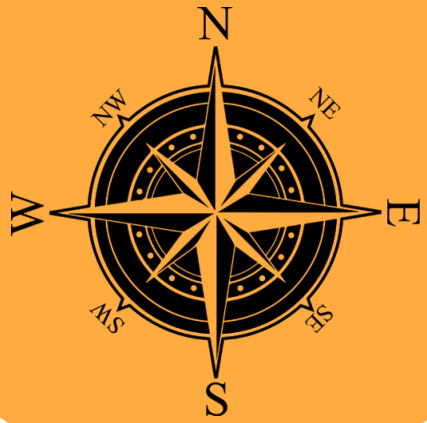

Which number marks the **Southeast** region of the U.S. on the map?

HINT:

Use the directions on the compass rose to point you in the right direction.

Guided Practice:

1.

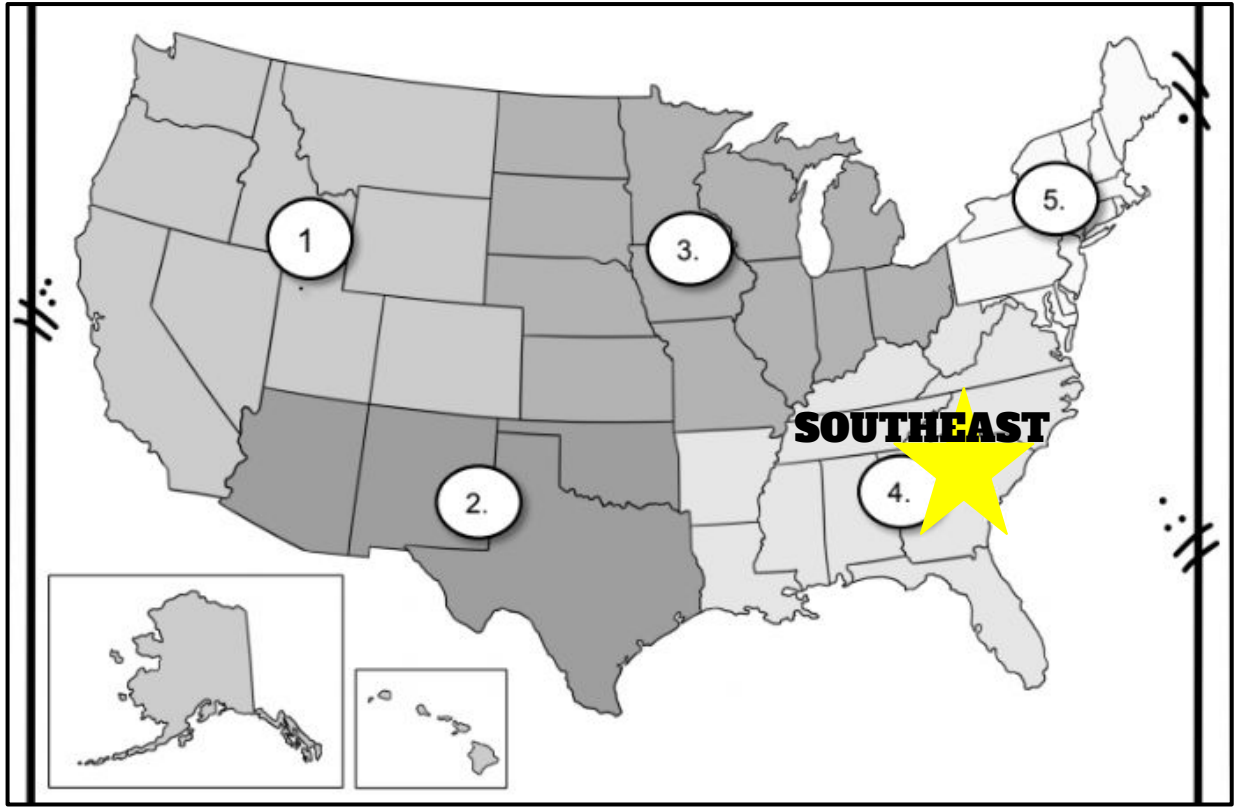

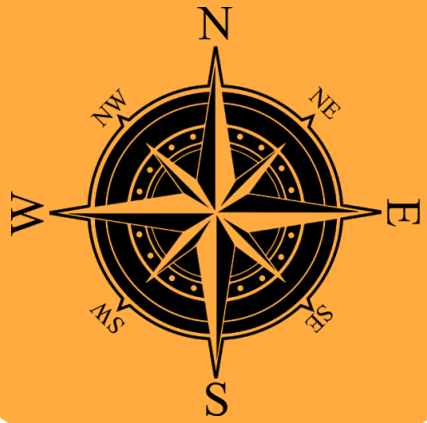

Which number marks the **Southeast** region of the U.S. on the map?

HINT:

Use the directions on the compass rose to point you in the right direction.

Guided Practice:

2. **Which of the following was NOT a cash crop in the Southeast?**

a. Cotton
b. Rice
c. Lettuce
d. Tobacco

3. **Which of the following is NOT commonly found in the Southeast?**

a. Deserts
b. Swamps
c. Rich soil
d. Beaches

Think back to the Virtual Trip from the start of today's lesson. If you need help, rewatch the video.

Guided Practice:

2. **Which of the following was NOT a cash crop in the Southeast?**

a. Cotton
b. Rice
★ Lettuce
d. Tobacco

Cotton, rice, and tobacco are often grown in the Southeast to bring in money.

Think back to the Virtual Trip from the start of today's lesson. If you need help, rewatch the video.

3. **Which of the following is NOT commonly found in the Southeast?**

★ Deserts
b. Swamps
c. Rich soil
d. Beaches

Because the Southeast is near the Atlantic Ocean and Gulf of Mexico, it is not a dry region.

Guided Practice:

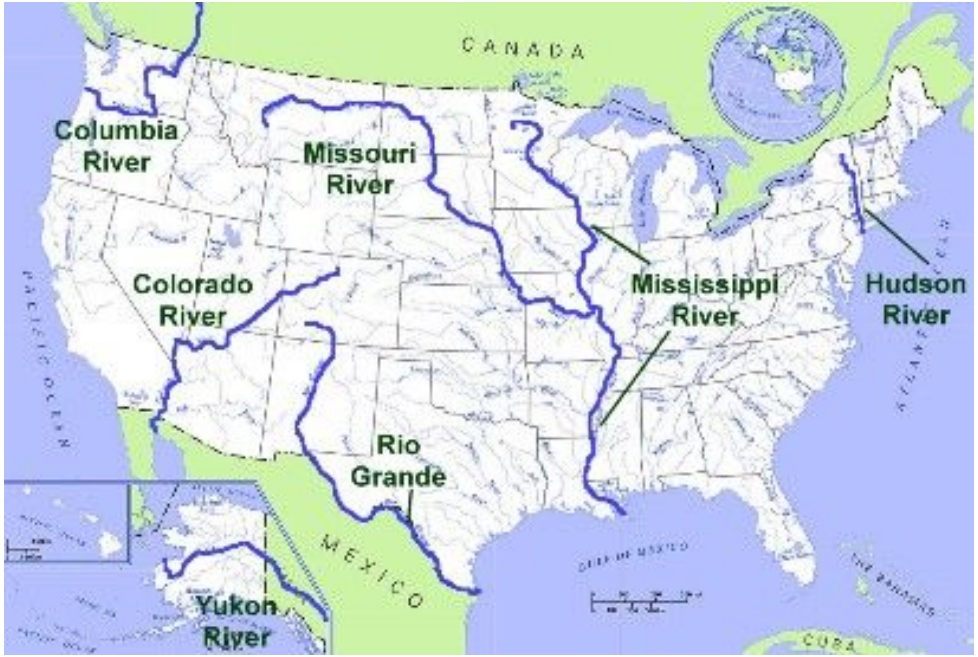

Use the map to answer the following:

4. Which river runs through the Southeast region?

a. Missouri River
b. Mississippi River
c. Hudson River
d. Rio Grande

Guided Practice:

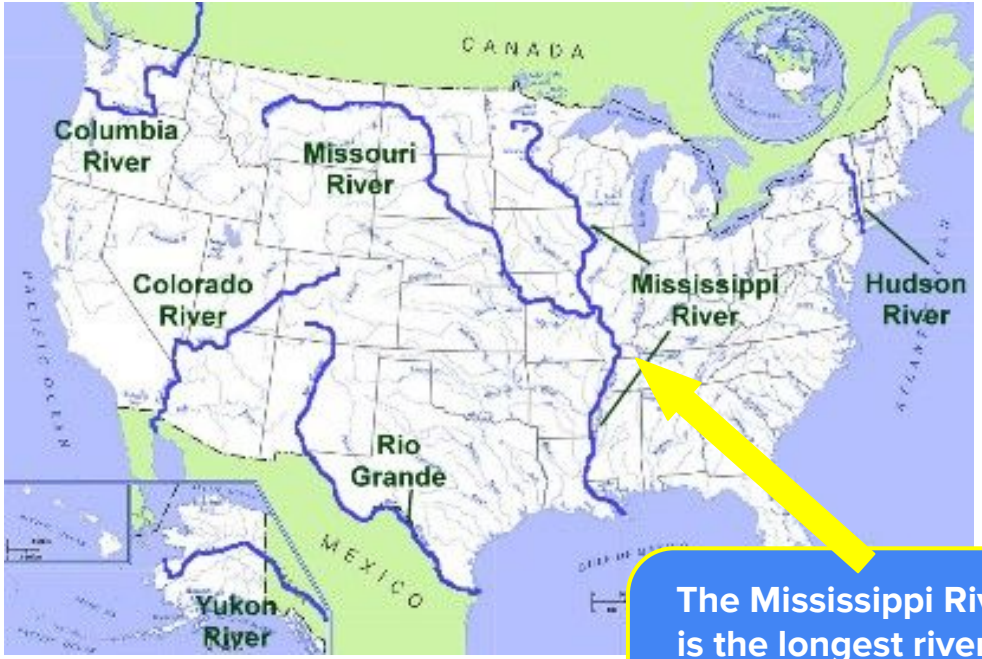

The Mississippi River is the longest river in the U.S.! It runs through the Midwest AND the Southeast!

Use the map to answer the following:

4. Which river runs through the Southeast region?

a. Missouri River
b. Mississippi River
c. Hudson River
d. Rio Grande

Practice on your own!

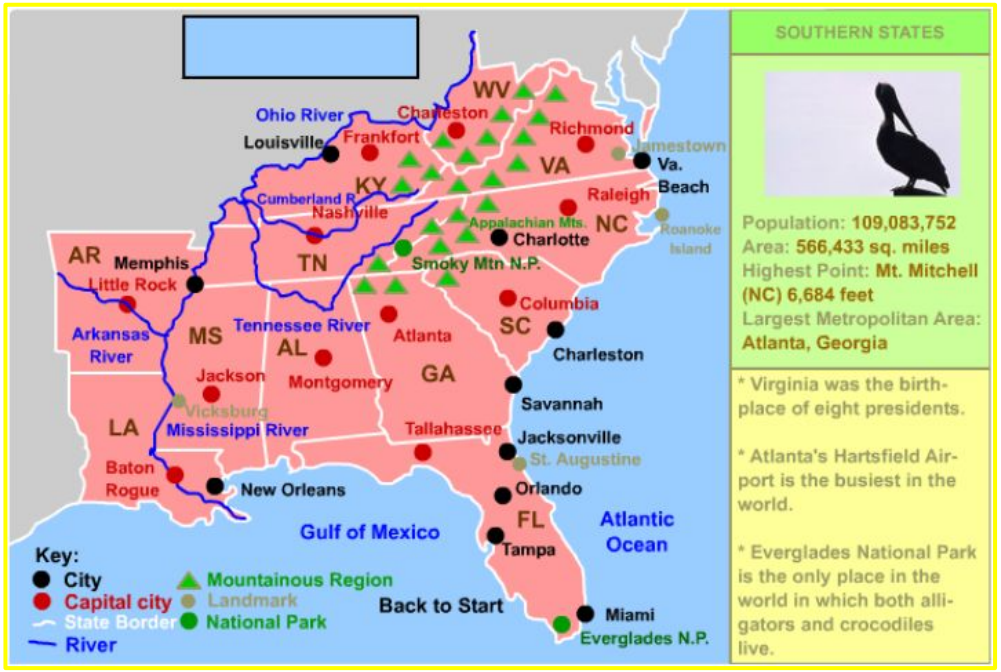

Click the image to explore landmarks, parks, cities, and other awesome features of the Southeast region! Choose at least 5 features to click and read about.

NOTE: This website calls this region "Southern States" or "The South." This is the *same* as what we are calling the "Southeast."

More practice on your own...

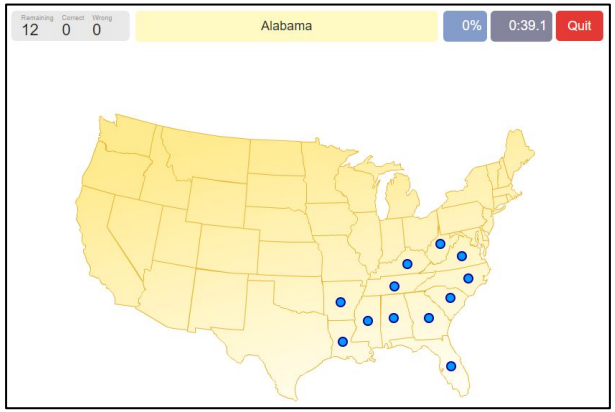

For further practice, try identifying which states are in the Southeast!

There are a dozen- can you name them all?

Directions:

- ➔ Click Southeast Region Quiz.
- ➔ The name of a state in that region will be shown at the top of the game screen.
- ➔ Click the blue dot on the given state.
- ➔ When you're finished, check your score! If it's below 100%, you can try again!

Self Check

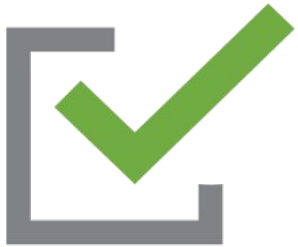

1. Was this lesson...
   - ❑ too easy?
   - ❑ just right?
   - ❑ too difficult?

2. Tell someone in your home three facts you learned about the Southeast region.

3. THINK: If you needed to move to the Southeast region, which state would you move to? Why?